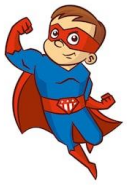

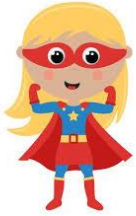

Superhero Mission:

Find the missing numbers

20 -

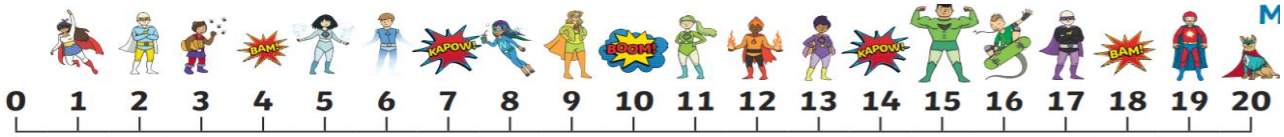

☐ = 12

20 - ☐ = 6

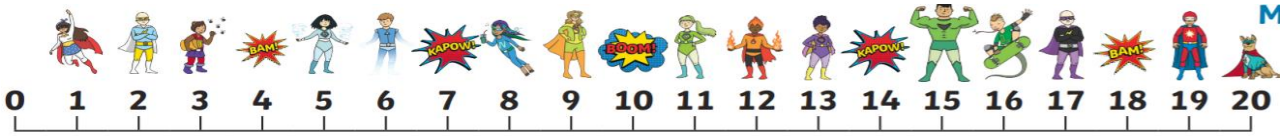

20 - ☐ = 8

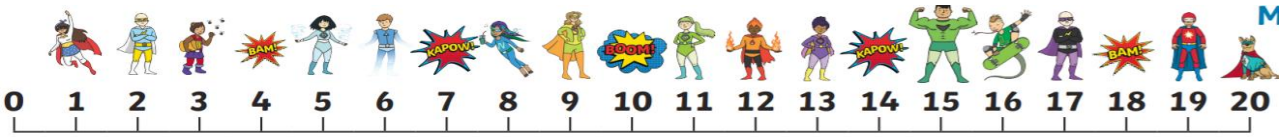

15 - ☐ = 4

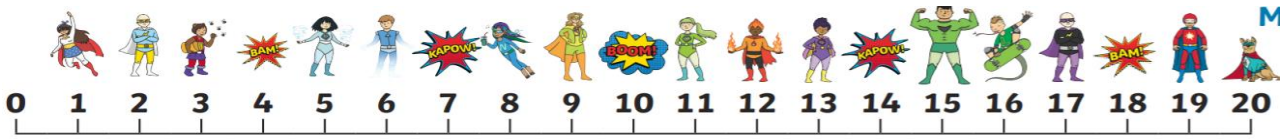

17 -

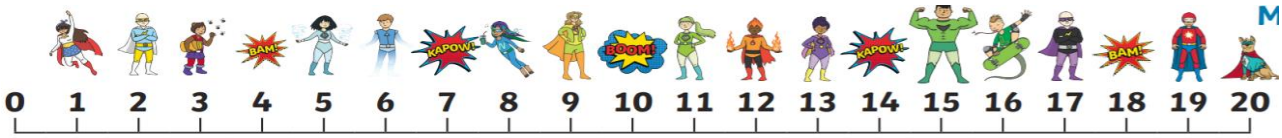

☐ = 10